ST PATRICK'S DAY

for adults

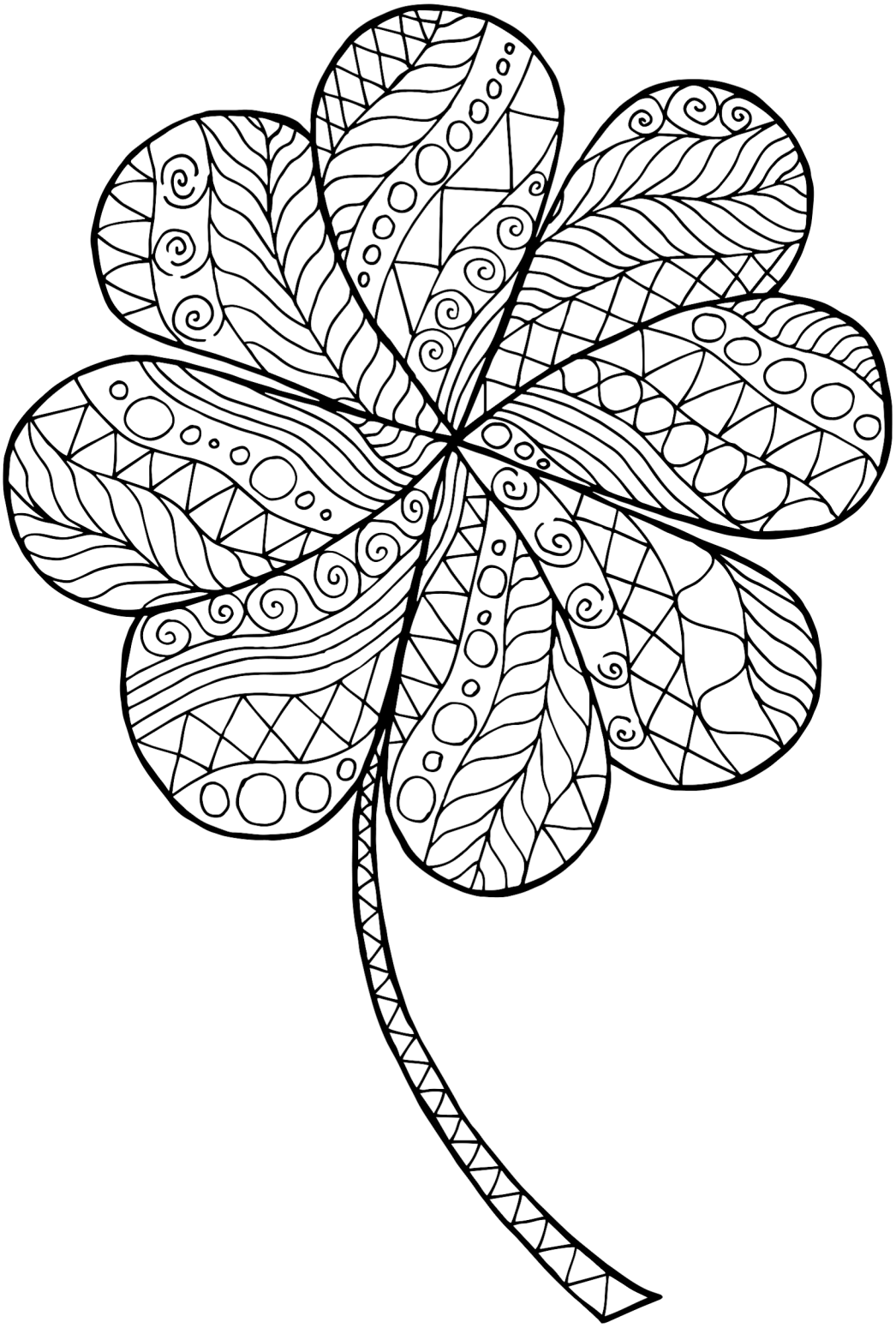

Happy St. Patricks Day!

Color the coins gold and the shamrocks green.
Count the total number of coins and shamrocks.

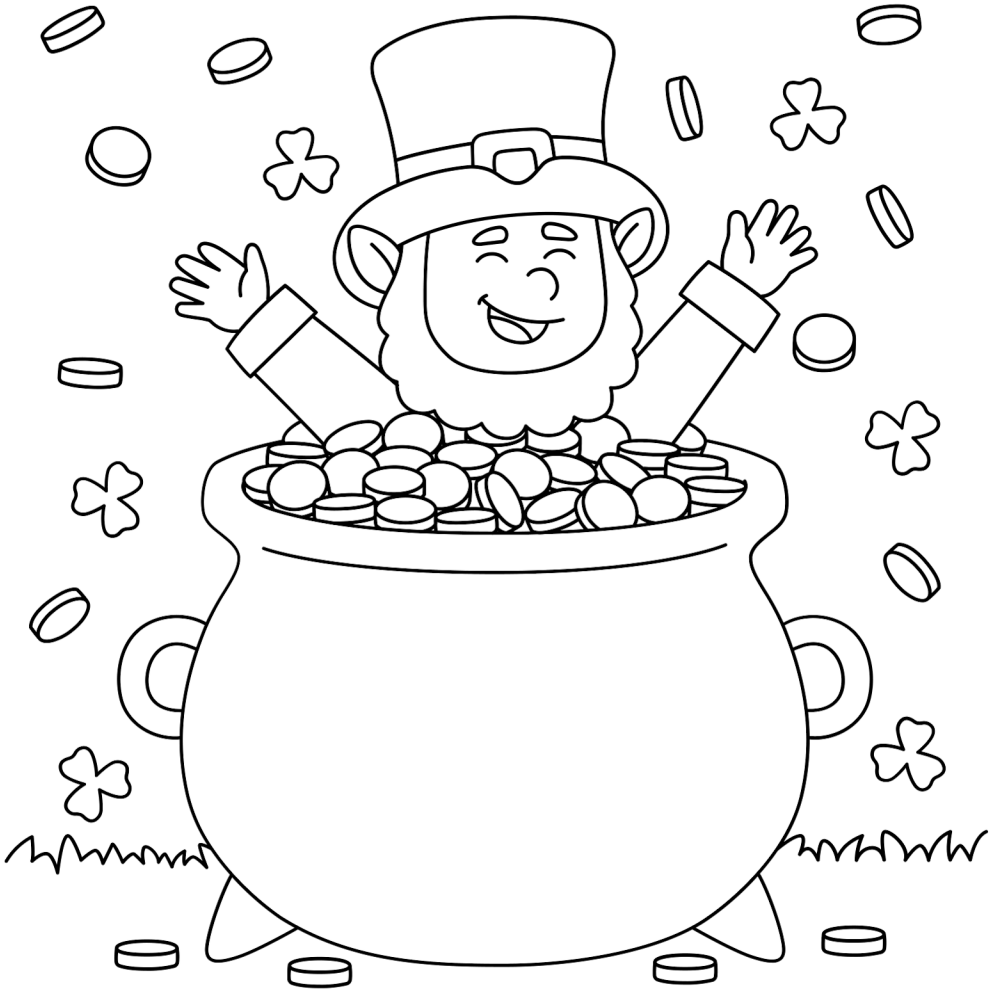

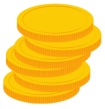

Coins_____

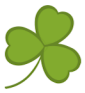

Shamrocks_____

St Patrick's day

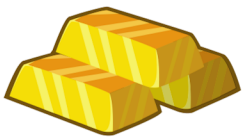

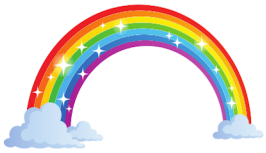

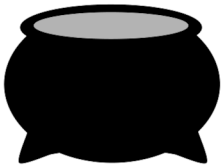

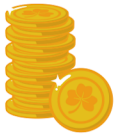

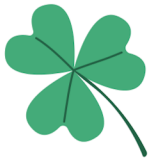

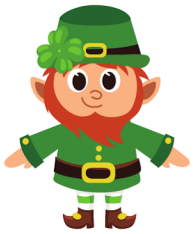

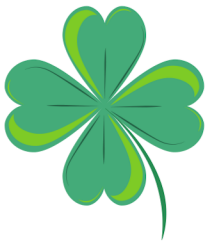

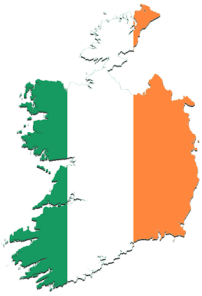

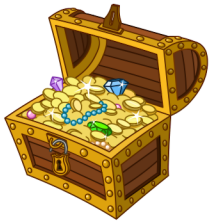

Find the words and write them under the pictures

gold coins shamrock pot clover rainbow
leprechaun treasure Ireland

P	T	G	S	Z	I	R	E	L	A	N	D
R	R	I	H	F	C	O	I	N	S	O	I
T	A	S	A	U	L	I	B	E	J	E	L
C	I	T	M	G	O	L	D	L	D	B	N
I	N	O	R	P	V	N	H	G	O	W	G
L	B	D	O	M	E	A	P	O	R	P	E
P	O	T	C	T	R	E	A	S	U	R	E
R	W	A	K	I	T	C	T	D	S	E	S
I	X	L	E	P	R	E	C	H	A	U	N
N	E	L	U	N	R	K	A	M	U	S	Z

ST. PATRICK'S DAY COUNTING

Circle the correct number of St. Patrick's Day picture

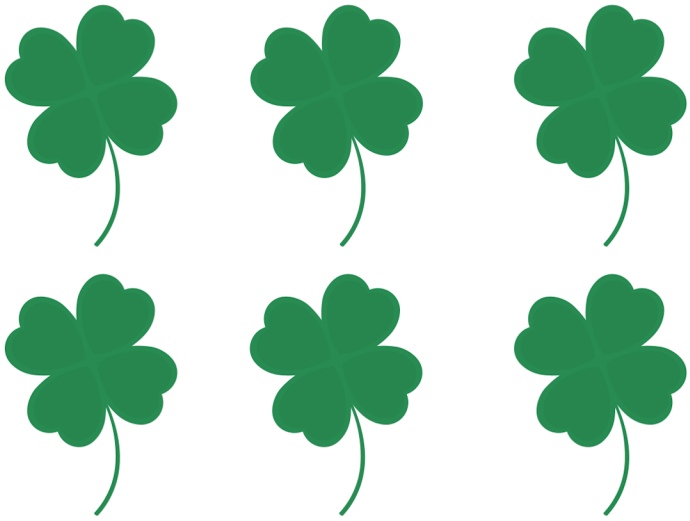

4 Shamrocks

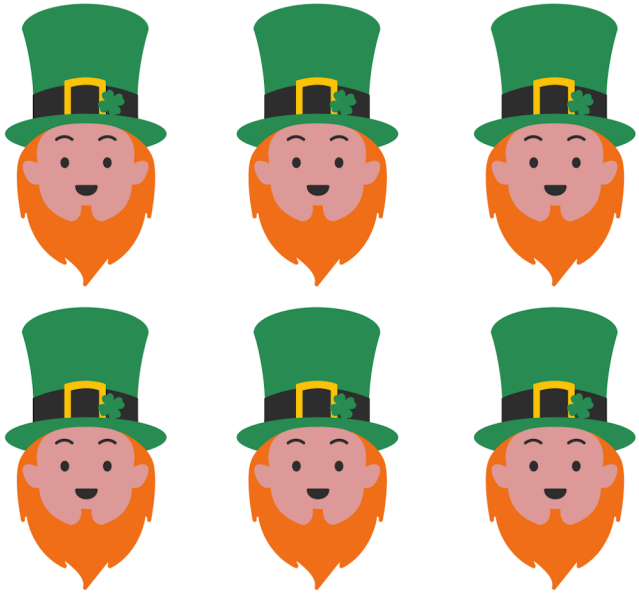

3 Leprechauns

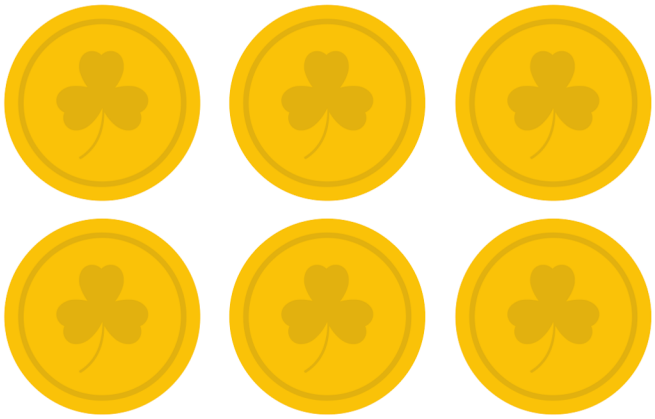

5 Gold Coins

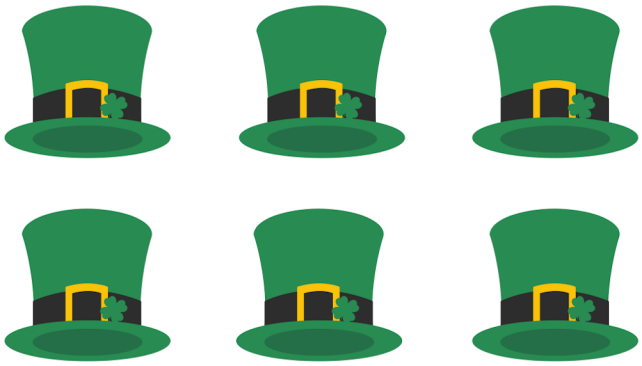

2 St. Patrick's Hat

ST. PATRICK'S DAY MATCHING

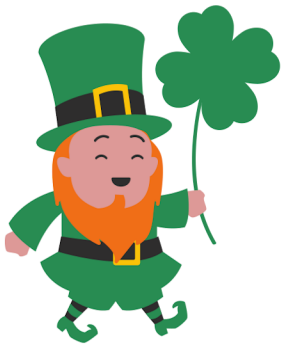

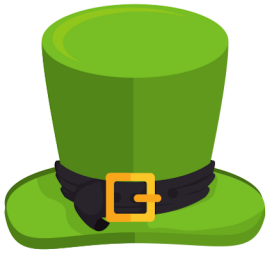

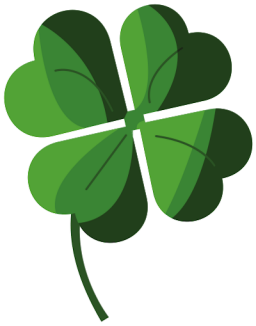

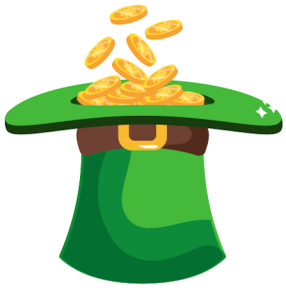

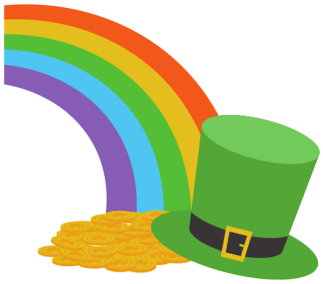

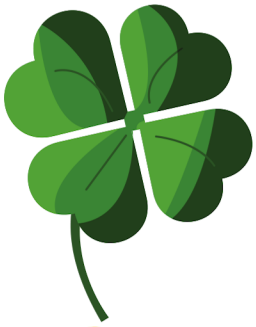

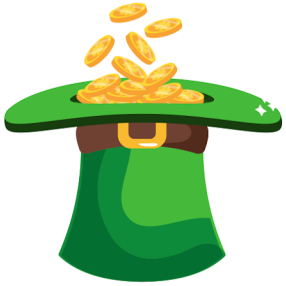

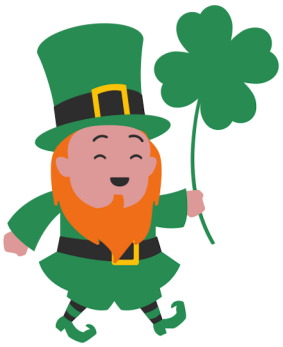

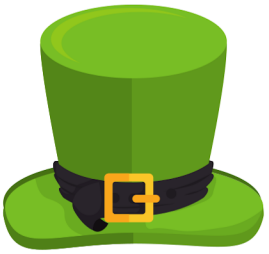

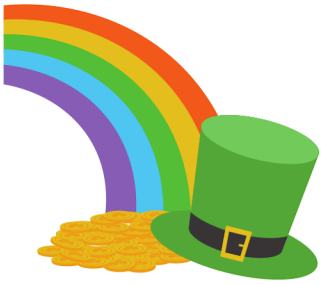

Draw a line to match the following pictures

SAINT PATRICK'S DAY

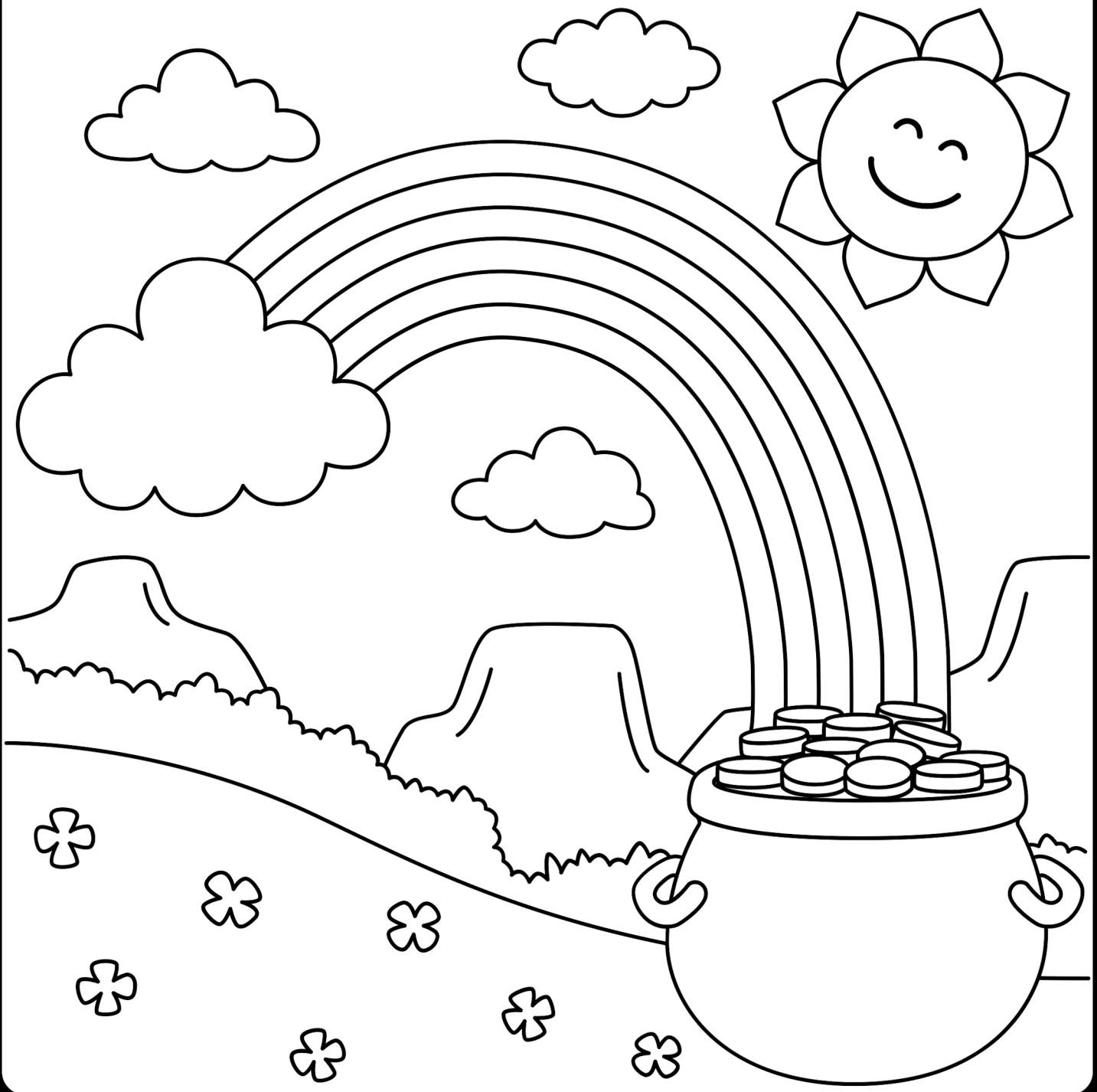

Green

green

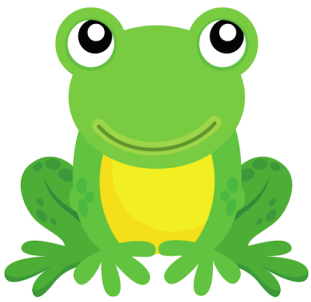

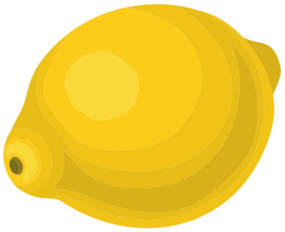

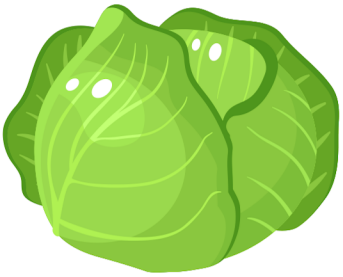

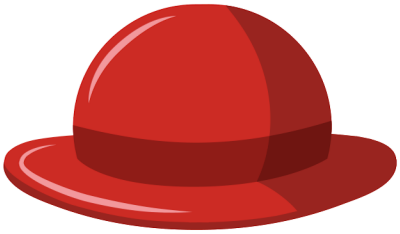

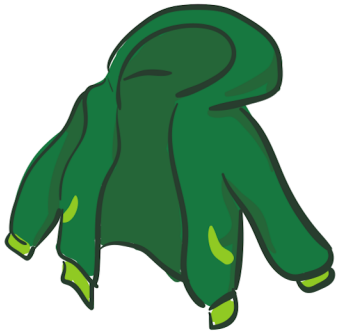

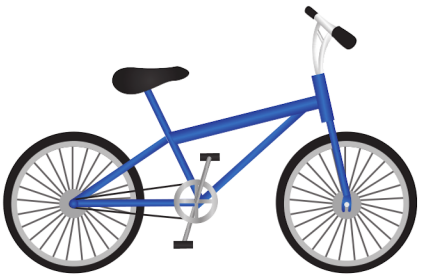

Put a square around the green objects.

Number Tracing Practice

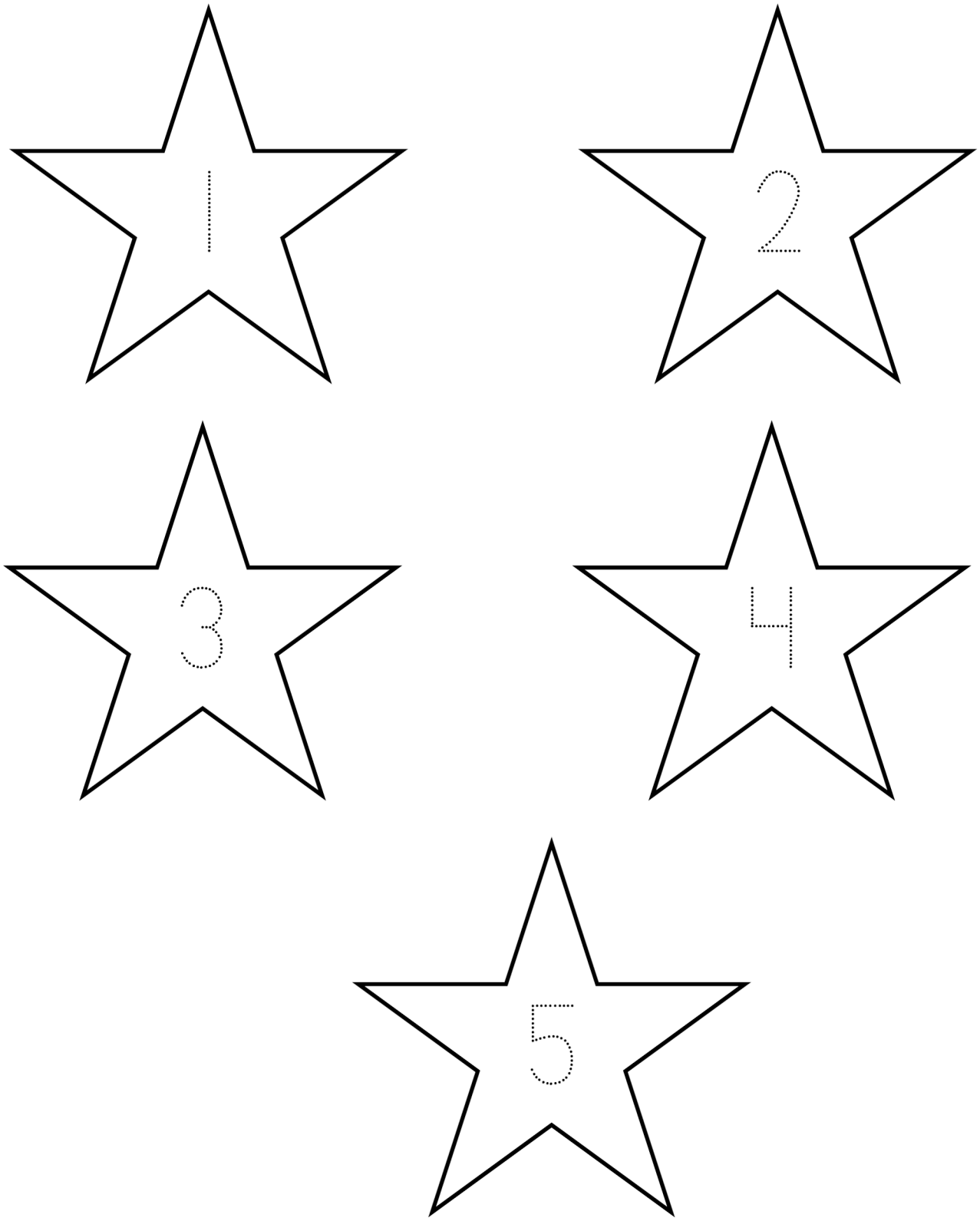

DIRECTIONS: HELP LUCKY PRACTICE HIS VOCABULARY. IF TIME PERMITS DRAW A ST. PATRICK'S DAY PICTURE ON THE BACK OF THIS SHEET.

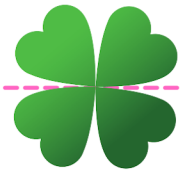

shamrock

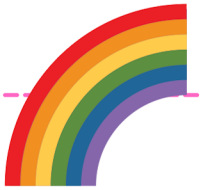

rainbow

gold

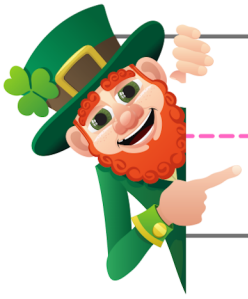

leprechaun

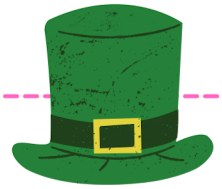

green

ST PATRICK'S DAY

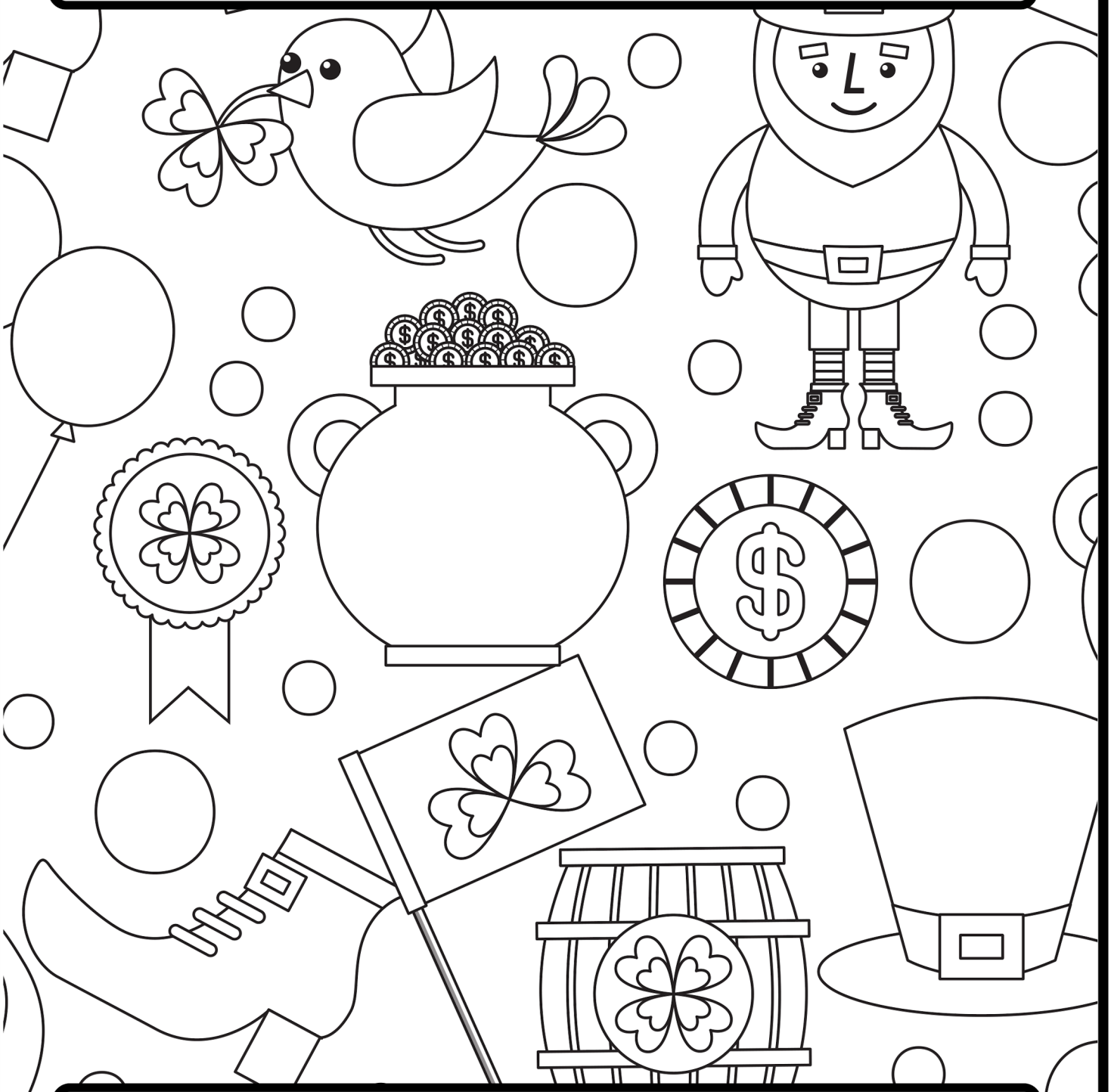

Name:

ST PATRICK'S DAY LUCKY PUZZLES

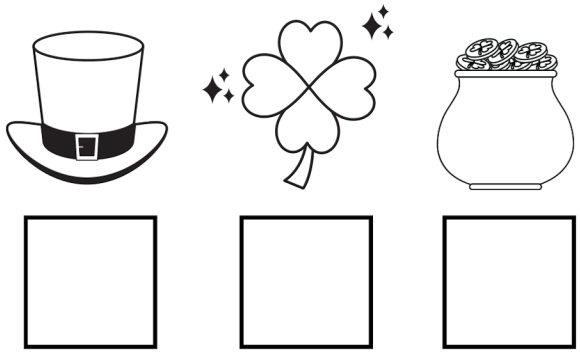

Instructions: Determine what each of the St Patrick's Day images represent in the following maths problems:

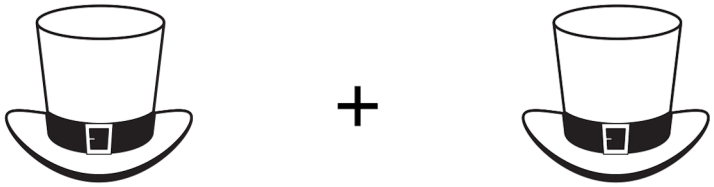

= 32

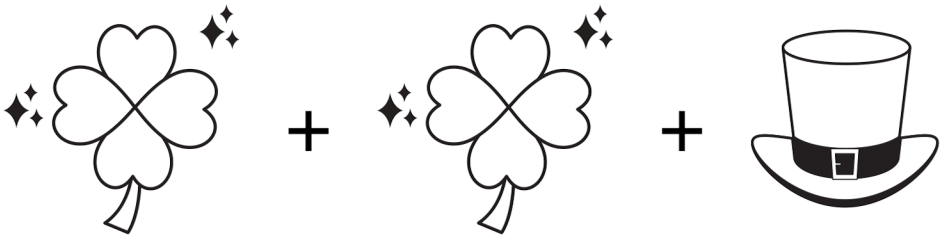

= 34

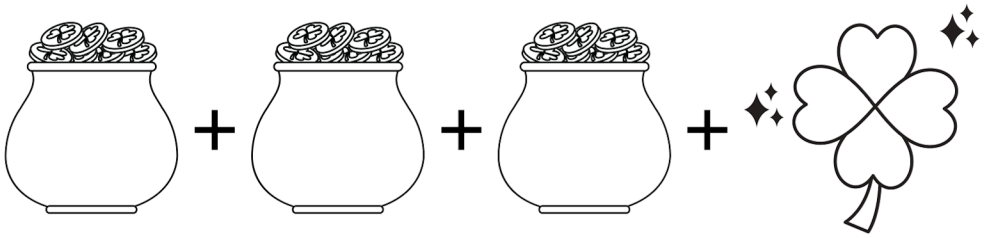

= 72

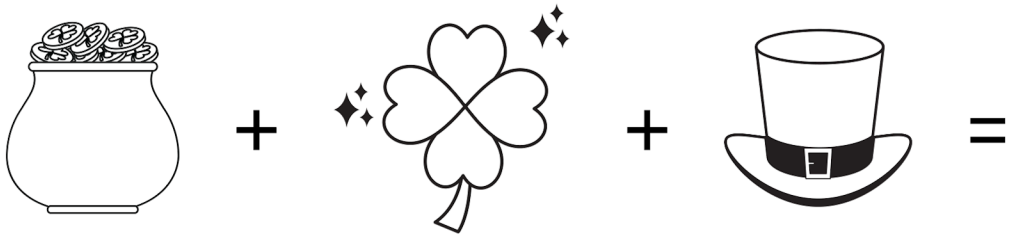

=

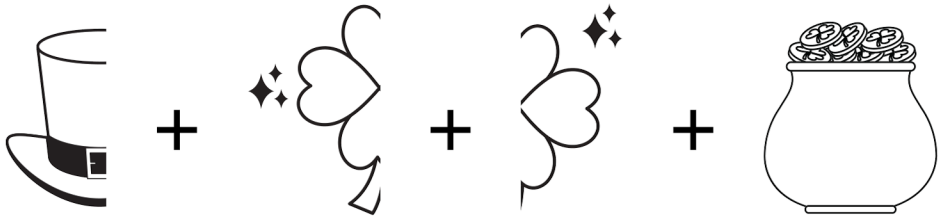

=

Name: _____ Date: _____

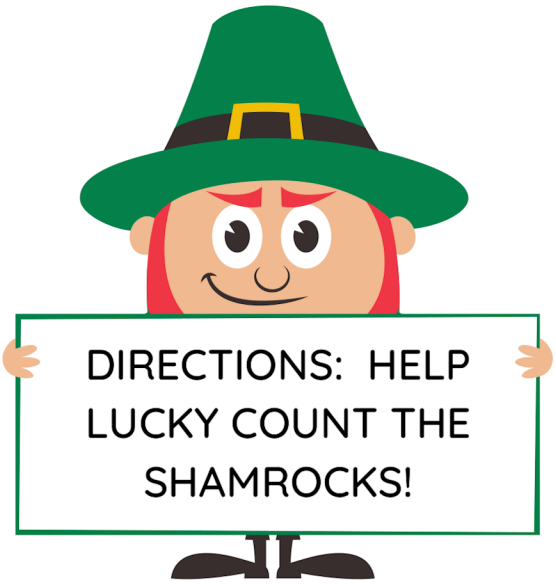

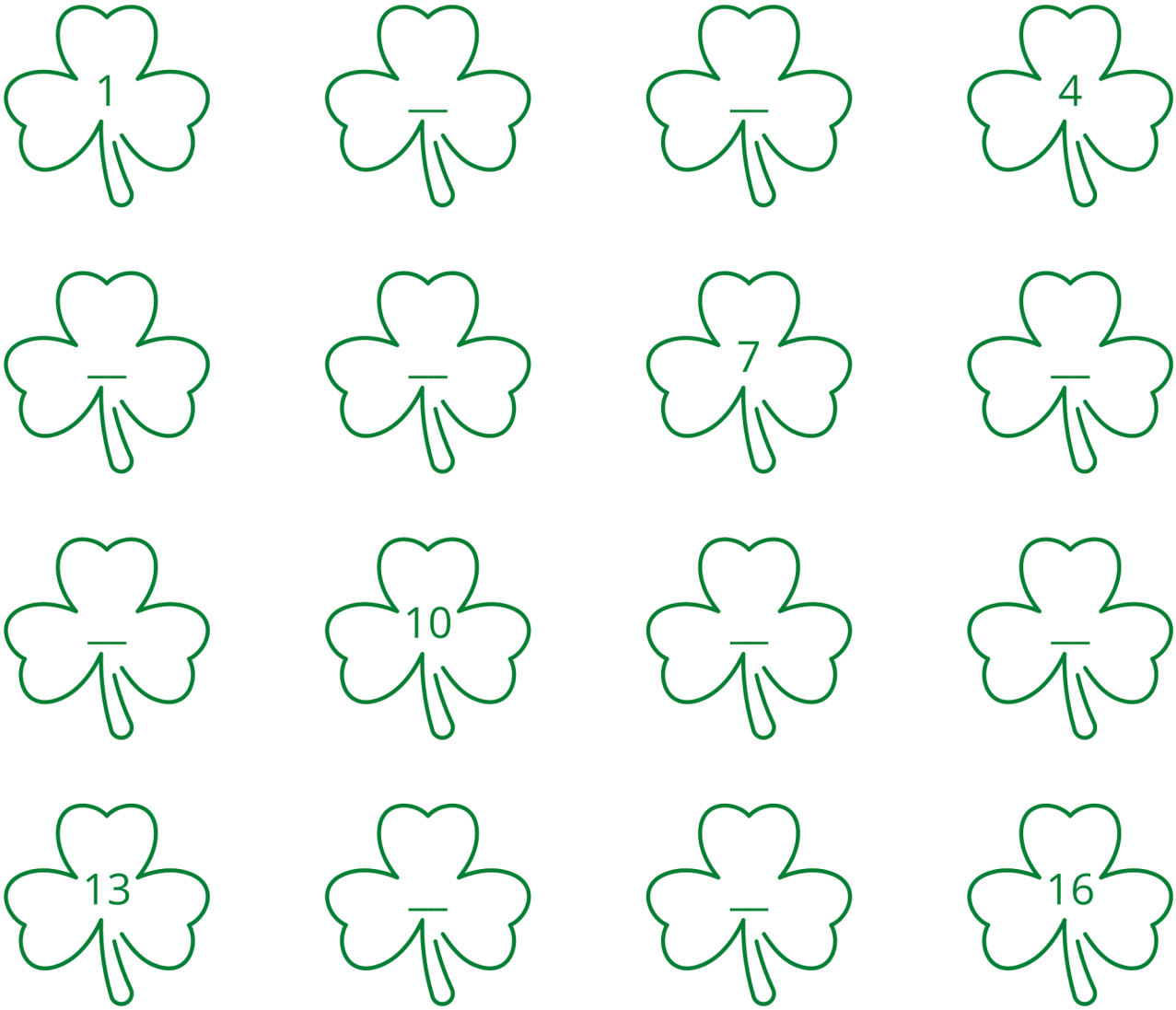

HOW MANY?

St.Patrick's Day

Count the coins and write the answer below.

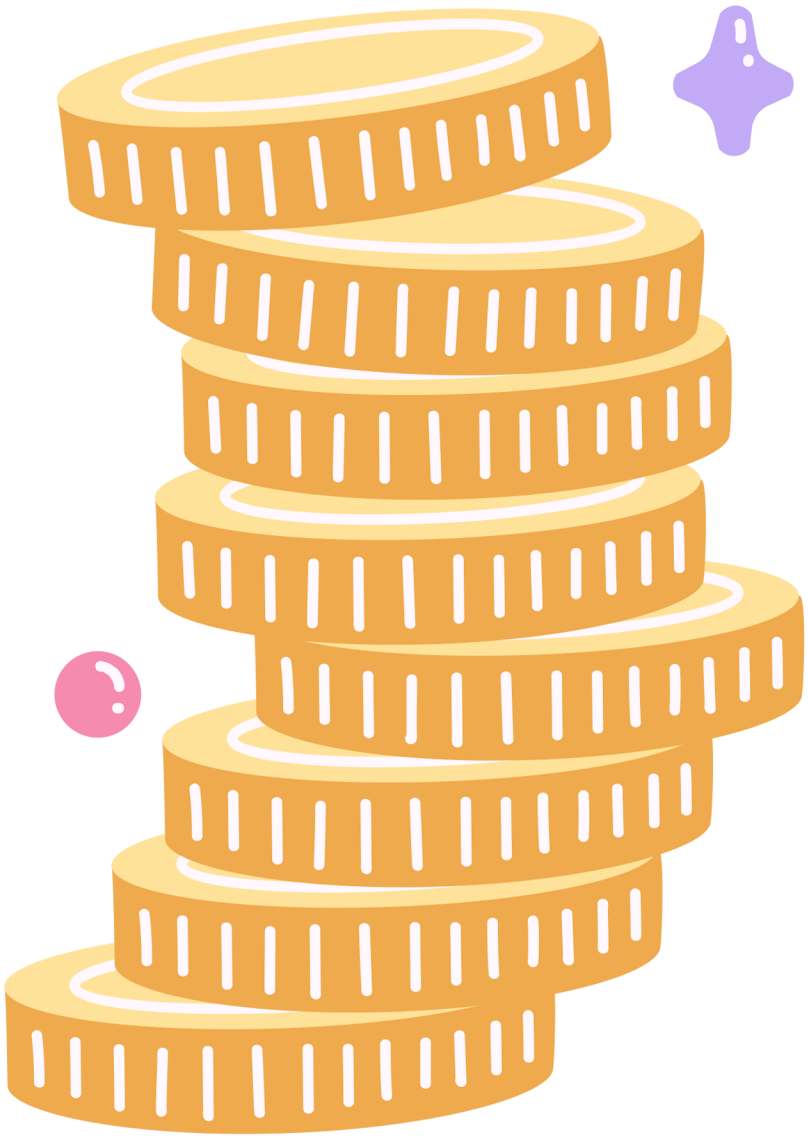

There are _____ coins.

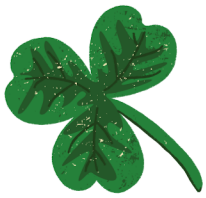

ST.PATRICK'S DAY

Shamlock Coloring

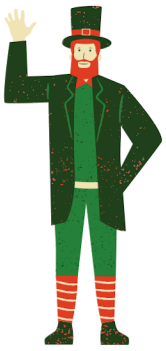

Color the correct number of the shamrocks.

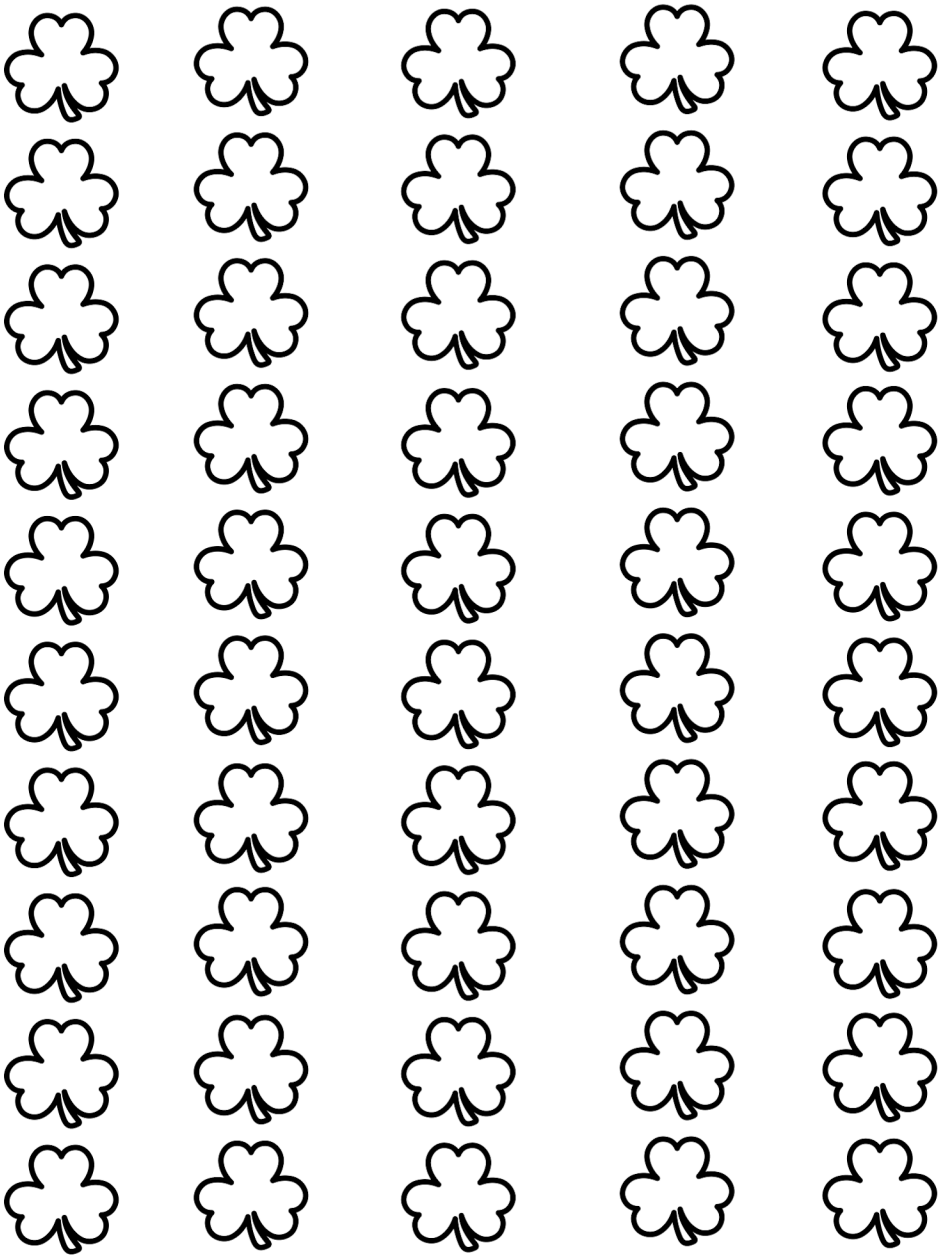

8 4 10 7 6

St. Patrick's Day Memory Game

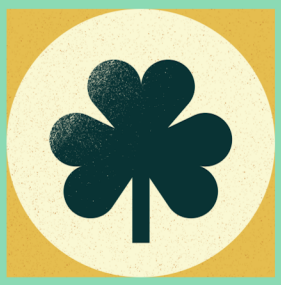

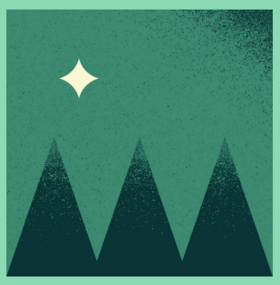

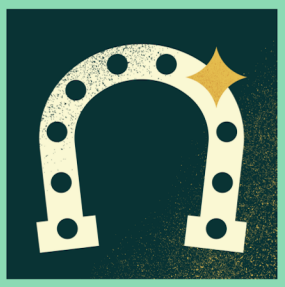

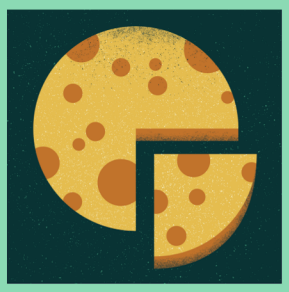

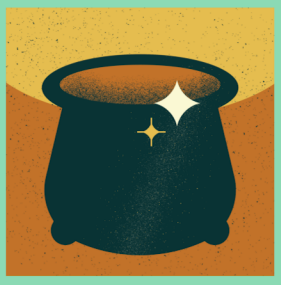

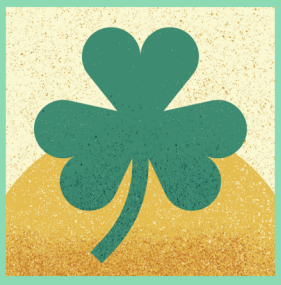

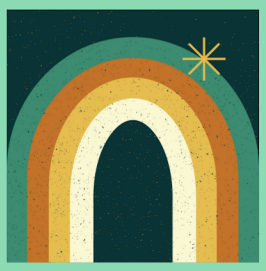

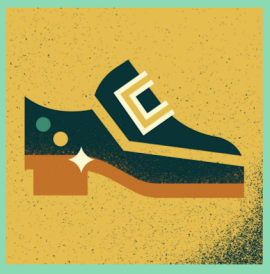

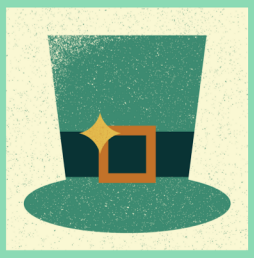

Print (2x), and cut the cards. When you find the pair, say their names in English.

HOW MANY?

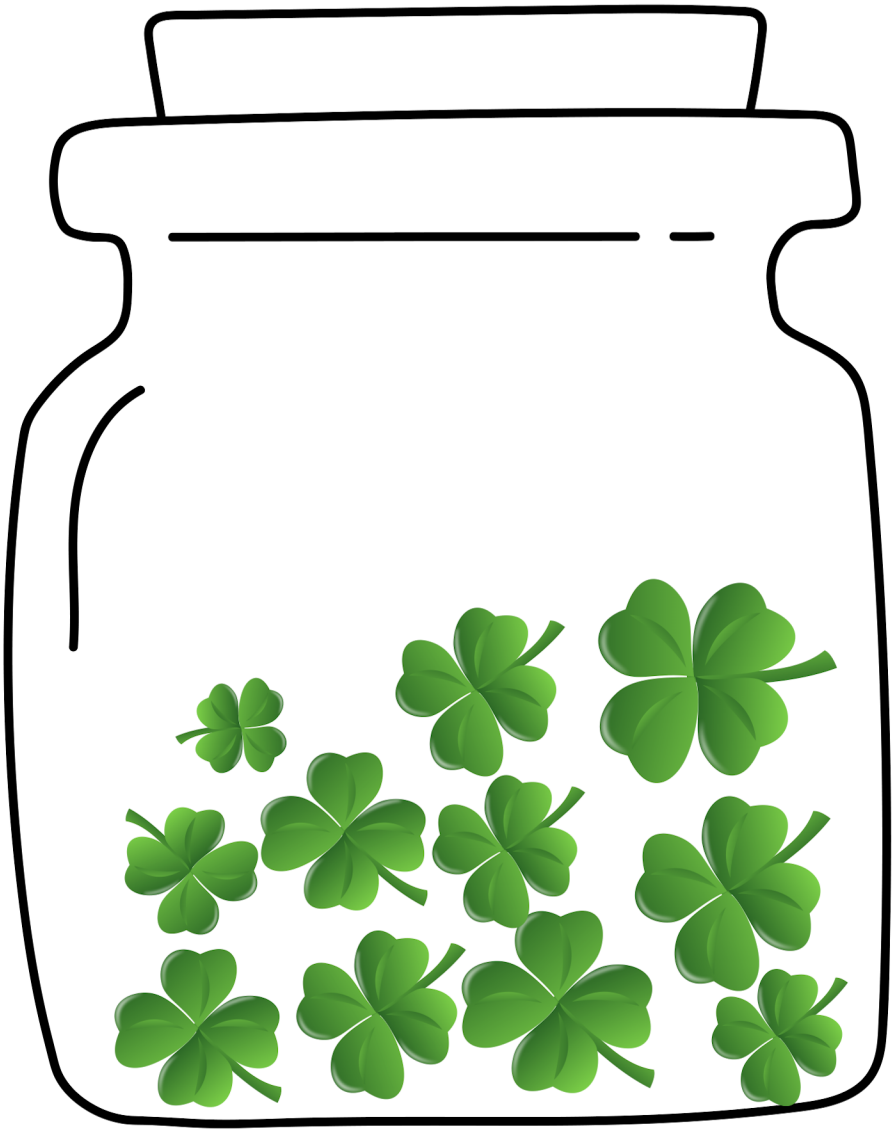

St.Patrick's Day

Count the shamrocks in the jar and write the answer below.

There are _____ shamrocks.

St. Patrick's Day Maze Puzzle

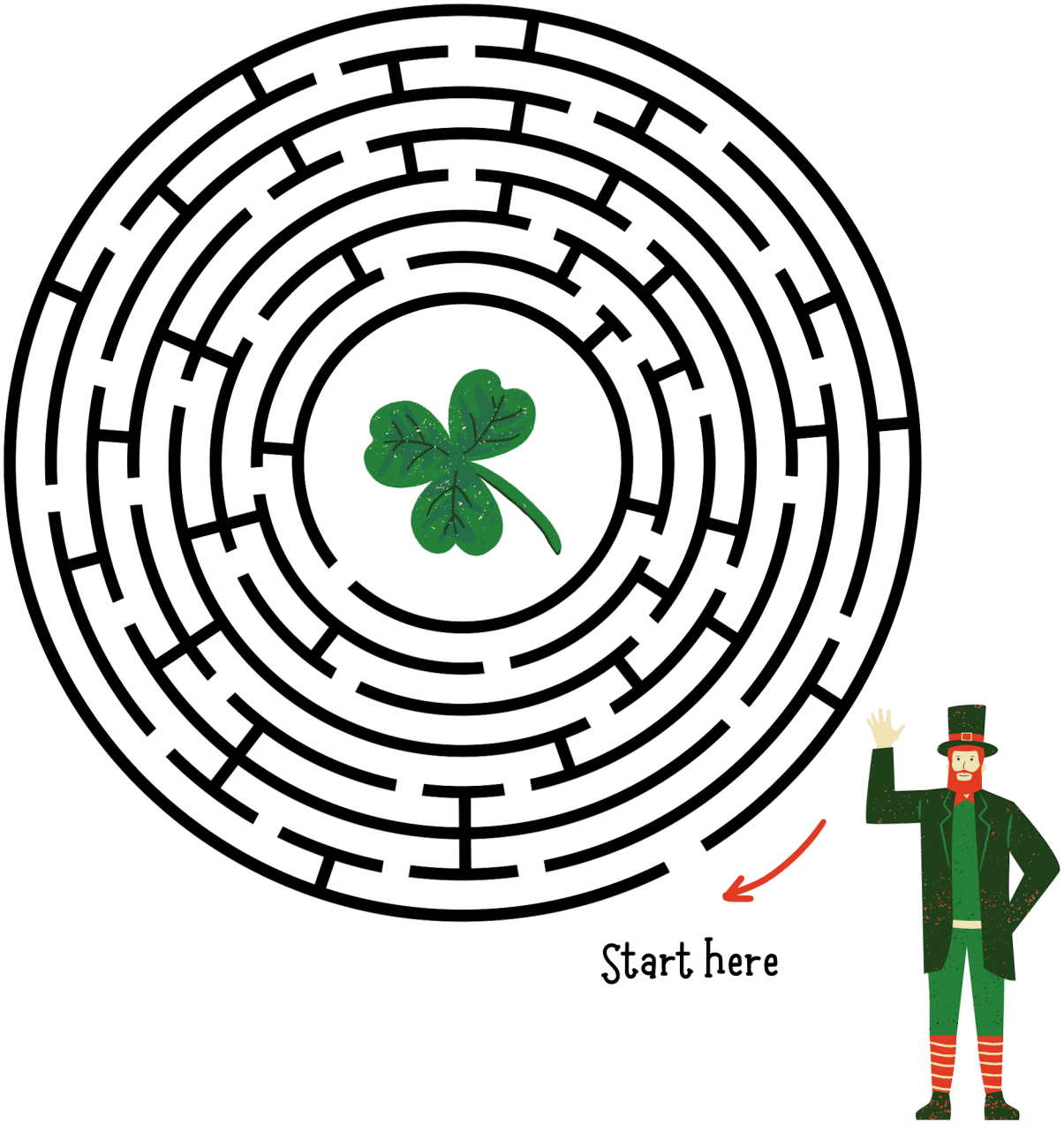

Help Lucky the leprechaun to find the way through to the shamrock.

How many?

St. Patrick's Day

Name: _____ Date: _____

Count the St. Patrick's Day items and mark the correct number below.

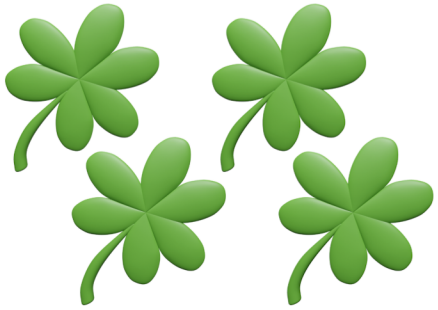

3 4 1

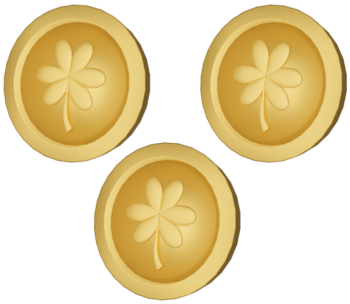

1 4 3

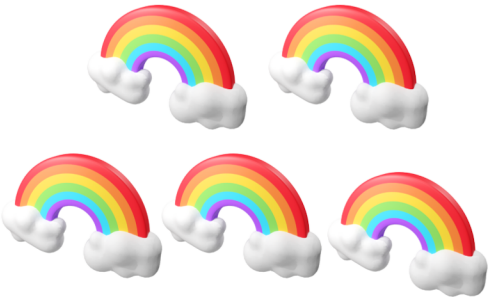

5 4 3

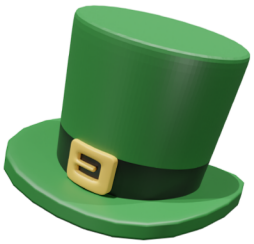

1 4 2